Name: _____ Date: _____

Handout
3 – 3
Section 17

Reinforcement

Prisms and Pyramids – Nets of Prisms and Pyramids

1.

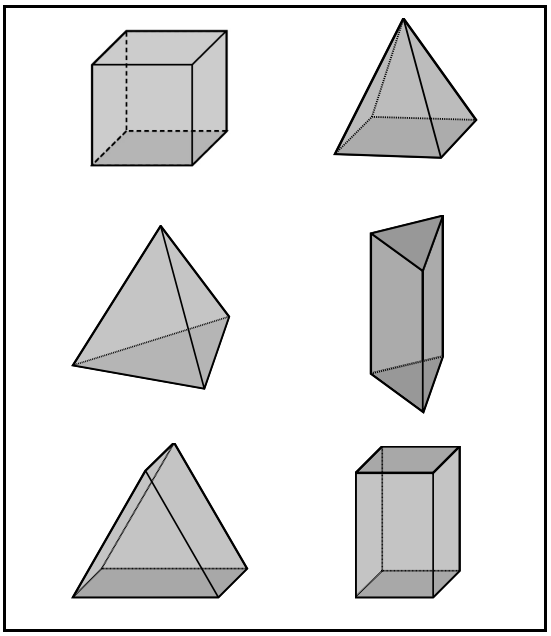

Circle the pyramids.

2.

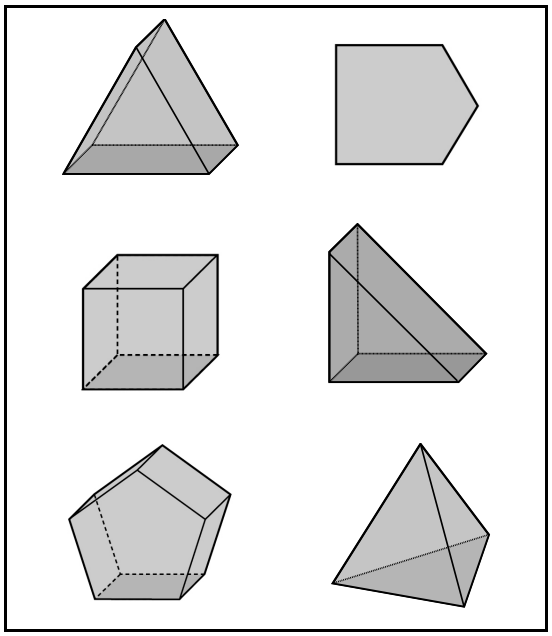

Circle the prisms.

3. Fill in the table.

Solid	Characteristics	Shape of the Base	Example
	Number of faces ☐ Number of edges ☐ Number of vertices ☐		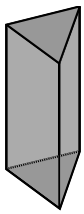
	Number of faces ☐ Number of edges ☐ Number of vertices ☐		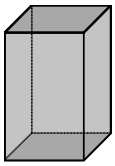

© **ERPI** Reproduction and/or adaptation authorized solely for classroom use with the *Numbers*, 2nd Edition, workbooks.

Name: _____ Date: _____

4.

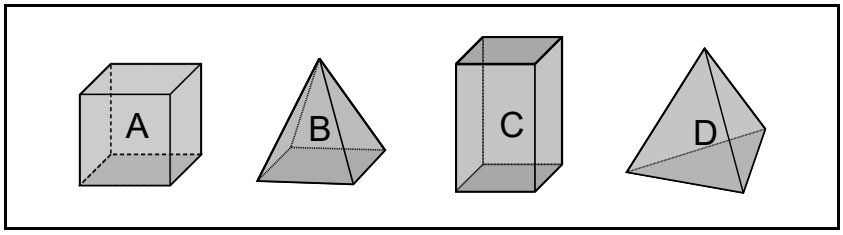

Look at the solids. **Answer** the questions.

a) Which solid has 5 faces?

b) Which solids have 8 vertices?

c) Which solid has 6 edges?

5. Draw the plane figures needed to build each solid.

	Solid	Plane Figures	Missing Figures
a)	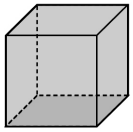	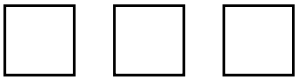	
b)	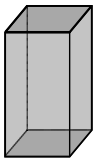	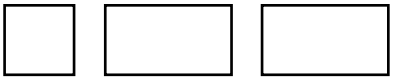	
c)	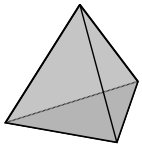	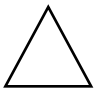	
d)	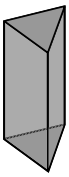	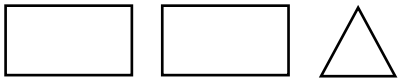	

© **ERPI** Reproduction and/or adaptation authorized solely for classroom use with the *Numbers*, 2nd Edition, workbooks.