Name: _____ Date: _____

Handout
4 – 1
Section 21

Reinforcement

Adding Decimal Numbers – Subtracting Decimal Numbers

1. Find the results of the additions and subtractions. **Line up** the digits and the decimal points.

a) 23.56 + 32.76 = ☐

My calculation

b) 56.29 – 25.24 = ☐

My calculation

c) 9.12 + 6.7 = ☐

My calculation

d) 14.6 – 8.54 = ☐

My calculation

e) 18.32 + 21.8 = ☐

My calculation

f) 34.76 – 21.9 = ☐

My calculation

g) 43.1 + 32.09 = ☐

My calculation

h)

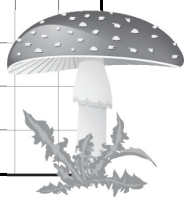

29.4 – 12 = ☐

My calculation

© **ERPI** Reproduction and/or adaptation authorized solely for classroom use with the *Numbers*, 2nd Edition, workbooks.

Name: _____ Date: _____

2. Before they left for the Outdoor Adventures Camp, Samuel, Bianca and Judith bought some camp gear. They each had $40.25. **Calculate** how much money each of them spent. Then **calculate** how much money they each had left.

Sunglasses	Binoculars	Backpack	Compass	Flashlight	Water bottle
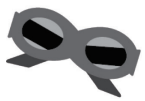	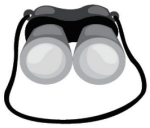	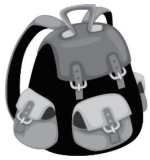	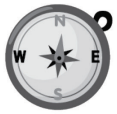	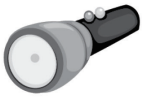	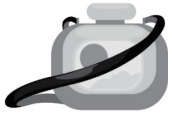
$16.45	$21.50	$22.65	$16.72	$12.87	$8.95

a) Samuel needed a flashlight and a backpack.

Money spent: _____

Money left over: _____

My calculations

b) Bianca needed binoculars and a water bottle.

Money spent: _____

Money left over: _____

My calculations

c) Judith needed sunglasses and a compass.

Money spent: _____

Money left over: _____

My calculations

© **ERPI** Reproduction and/or adaptation authorized solely for classroom use with the *Numbers*, 2nd Edition, workbooks.