Name: _____ Date: _____

Handout
4 – 6
Section 26

Reinforcement

Units of Measure for Time – Telling Time – Volume, Capacity, Mass

1. Write the time shown on each clock.

a)

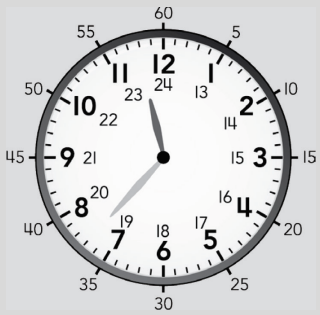

b)

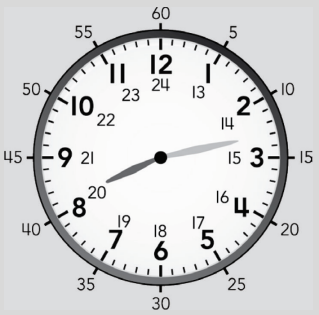

2. Draw the little hand (hours) and the big hand (minutes) on each clock.

a) **12:40**

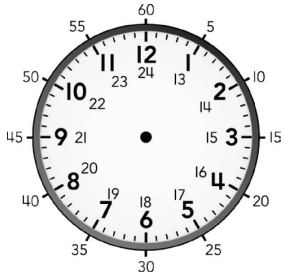

b) **9:30**

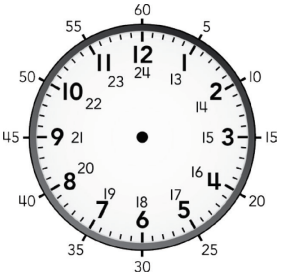

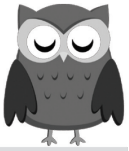

c) **3:13**

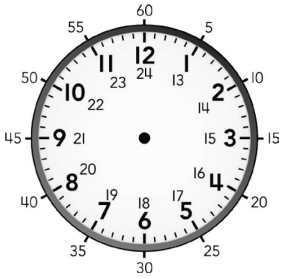

d) **5:50**

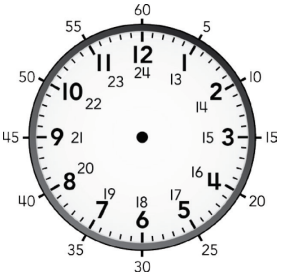

3.

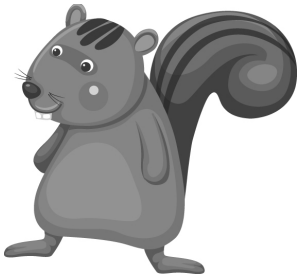

Convert the time measurements.

a) 3 years is equal to _____ months.

b) 120 minutes is equal to _____ hours.

c) 21 days is equal to _____ weeks.

© **ERPI** Reproduction and/or adaptation authorized solely for classroom use with the *Numbers*, 2nd Edition, workbooks.

Name: _____ Date: _____

4.

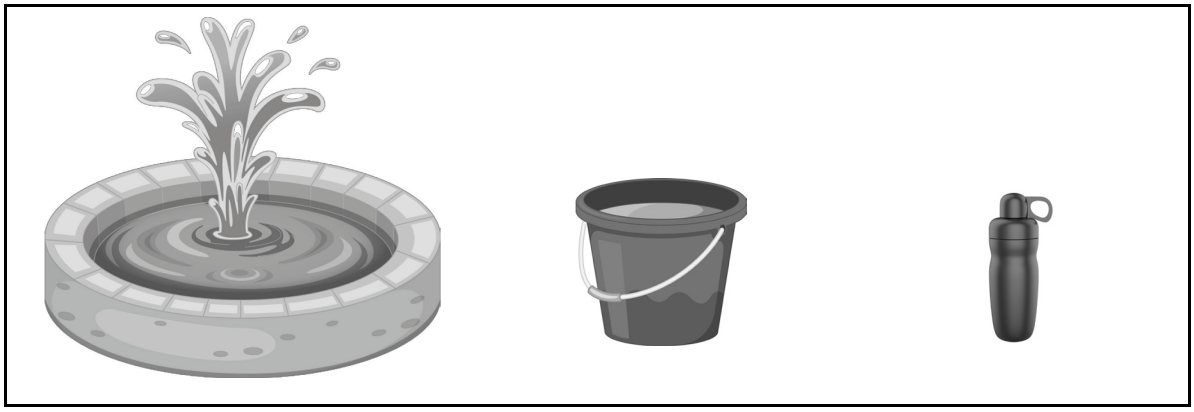

Draw an X on the container with the smallest capacity.

5. Draw an X on the object with the smaller mass.

a)

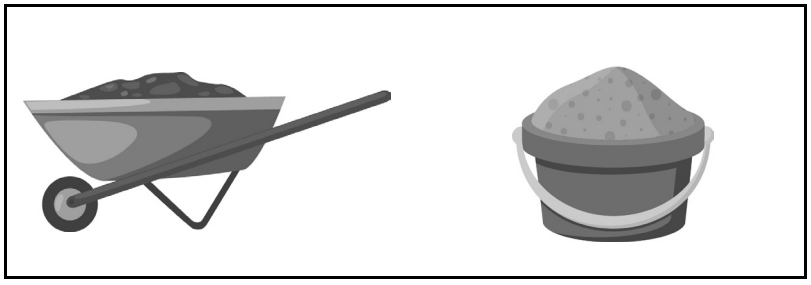

b)

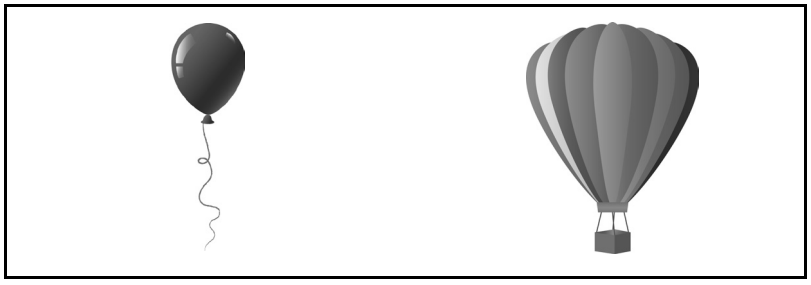

6. Put the boxes in increasing order of volume.

A

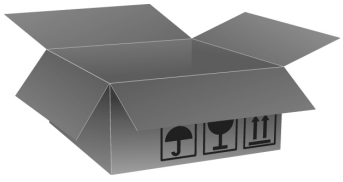

B

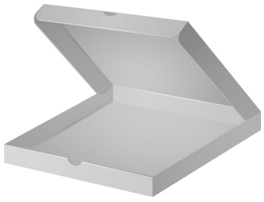

C

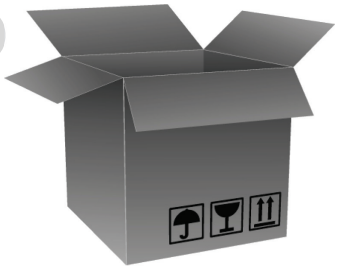

© **ERPI** Reproduction and/or adaptation authorized solely for classroom use with the *Numbers*, 2nd Edition, workbooks.