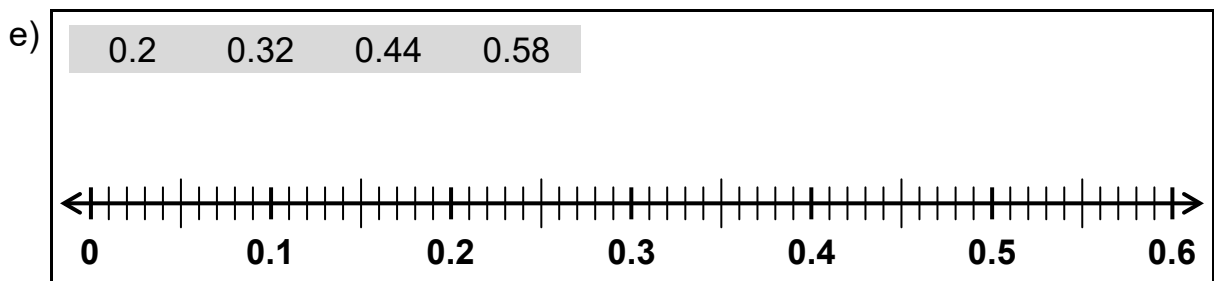

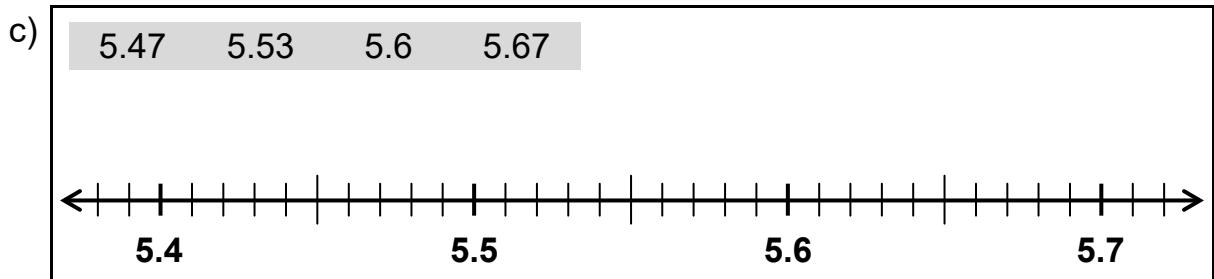
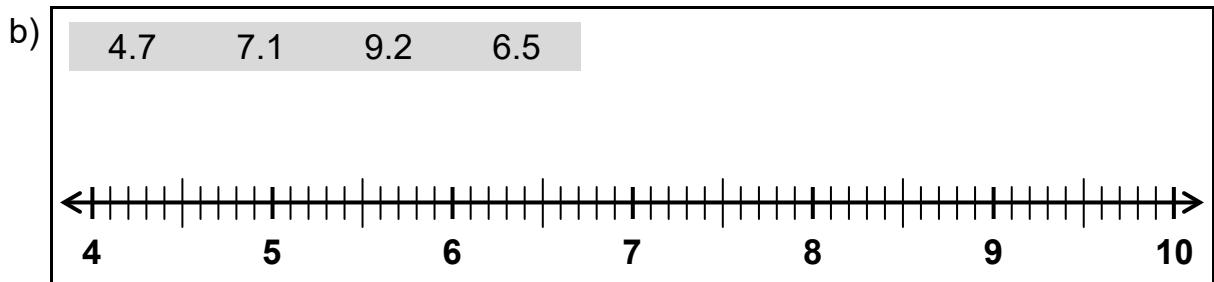
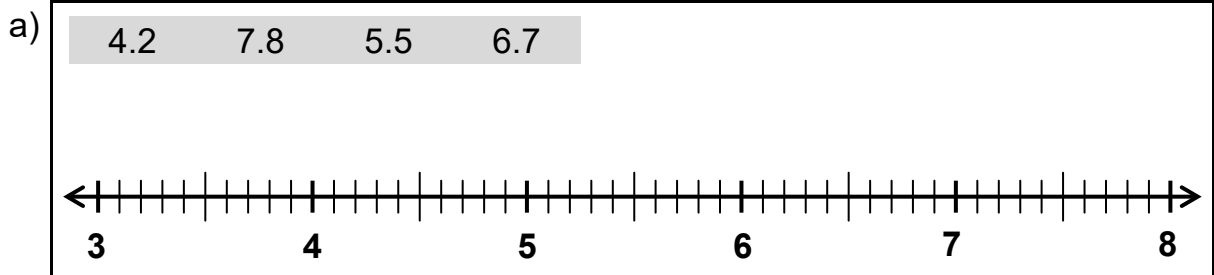



**Handout****Reinforcement****2 – 6**  
Section 14**Decimal Numbers –  
Coins and Decimal Numbers****1. Locate** each decimal number on the number line.

**2. Colour** equivalent expressions the same colour.


$3 \frac{45}{100}$	14.78	$45 \frac{3}{10}$	Three and forty-five hundredths
45.3	41.08	$14 \frac{78}{100}$	Forty-one and eight hundredths
$41 \frac{8}{100}$	Forty-five and three tenths	3.45	Fourteen and seventy-eight hundredths

**3. Write** the price of each article.


a) Sheet music:



b) Pin:



c) Music notebook:



d) Concert poster:

