Name: _____ Date: _____

Handout
3 – 4
Section 18

Reinforcement

Division

1.

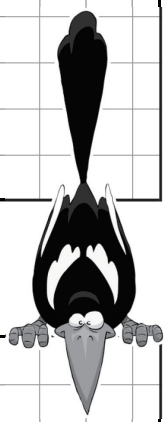

Represent the divisions. **Write** the quotients.

a) 224 ÷ 2 = ☐

b) 220 ÷ 2 = ☐

c) 366 ÷ 3 = ☐

d) 93 ÷ 3 = ☐

e) 248 ÷ 2 = ☐

f) 266 ÷ 2 = ☐

© **ERPI** Reproduction and/or adaptation authorized solely for classroom use with the *Numbers*, 2nd Edition, workbooks.

Name: _____ Date: _____

2. Find the quotients. **Represent** the divisions if you need to.

a) 164 ÷ 2 = ☐

b) 126 ÷ 3 = ☐

c) 303 ÷ 3 = ☐

d) 264 ÷ 3 = ☐

e) 348 ÷ 3 = ☐

f) 324 ÷ 3 = ☐

© **ERPI** Reproduction and/or adaptation authorized solely for classroom use with the *Numbers*, 2nd Edition, workbooks.