Name: _____ Date: _____

Handout
4 – 8
Section 28

Reinforcement

Equivalent Expressions – Equalities and Inequalities – Decimal Numbers and Fractions – Fractions and Percentages

1. Write the correct symbol between the expressions: = or ≠.

a) 41 + 13 ☐ 6 × 9

b) 89 – 28 ☐ 30 + 28

c) 8 × 4 ☐ 40 – 4

d) 60 + 8 ☐ 80 – 12

My calculations

2.

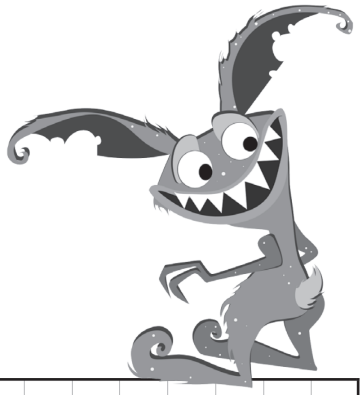

Match the equivalent expressions.

a) 45 × 3 •	• 51 × 4
b) 200 + 4 •	• 215 + 118
c) 567 – 234 •	• 75 + 60

My calculations

© **ERPI** Reproduction and/or adaptation authorized solely for classroom use with the *Numbers*, 2nd Edition, workbooks.

Name: _____ Date: _____

3. Write the decimal number, the fraction and the percentage that match the coloured part of each grid.

	Representation	Decimal Number	Fraction	Percentage
a)	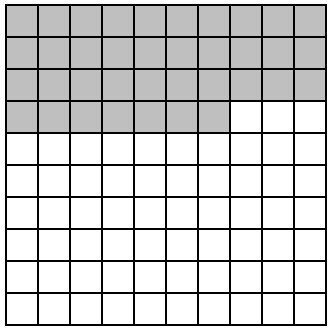			
b)	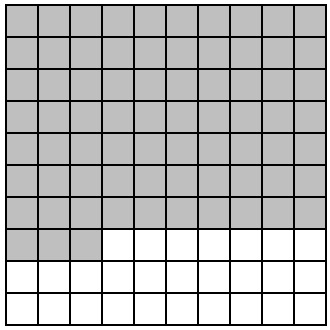			
c)	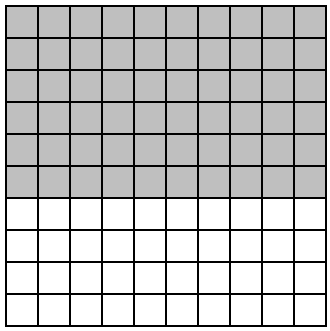			
d)	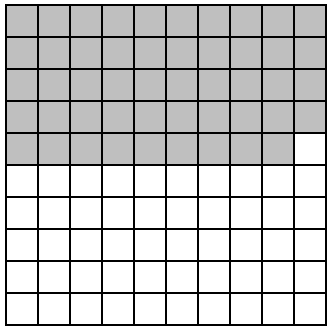			

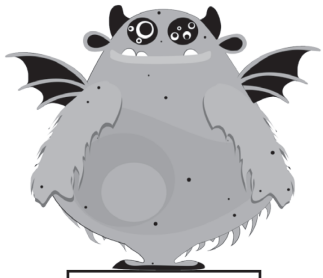

© **ERPI** Reproduction and/or adaptation authorized solely for classroom use with the *Numbers*, 2nd Edition, workbooks.